Name: _____

Triangles Worksheet

Classify the following triangles by angles and sides.

Triangle	By Angles	By Sides
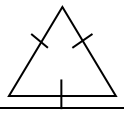	**1.**	**2.**
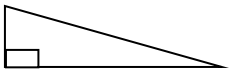	**3.**	**4.**
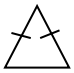	**5.**	**6.**
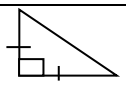	**7.**	**8.**
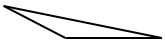	**9.**	**10.**
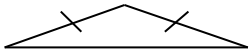	**11.**	**12.**

Find the missing angle measures.

13.

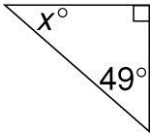

14.

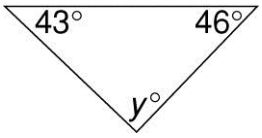

15.

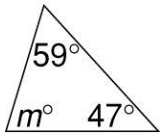

16.

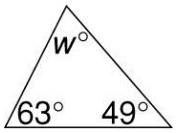

17.

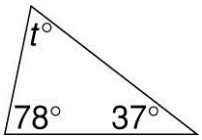

18.

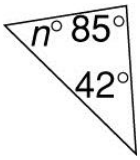

19.

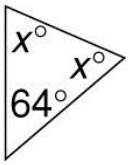

20.

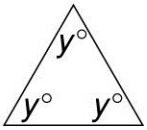

21.

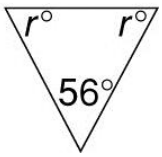

22. Can you make a triangle with sides of 11, 4 and 9?

23. Can you make a triangle with sides of 6, 3 and 8?

24. Can you make a triangle with sides of 3, 7 and 10?